Policz takie same figury po lewej stronie karty i po prawej stronie karty. Porównaj ich liczbę. Wpisz odpowiednie liczby i znaki.

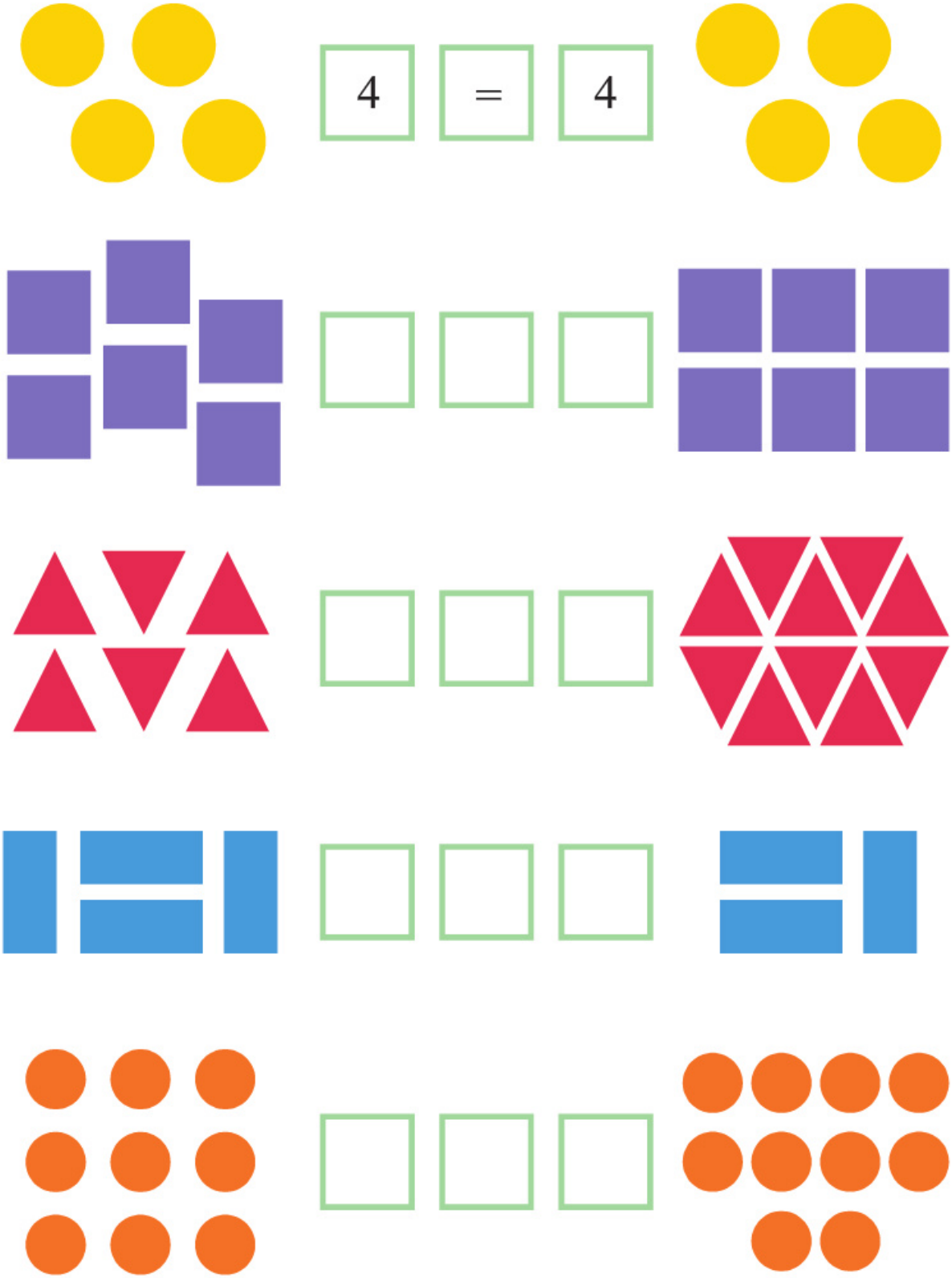

Wykonaj działania samodzielnie lub z pomocą nauczyciela. Wpisz odpowiednie liczby.

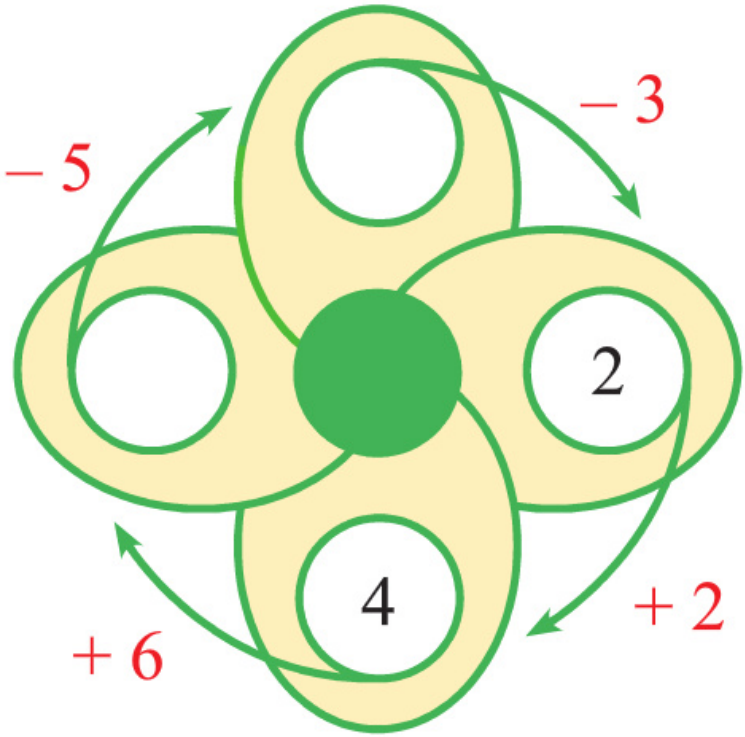

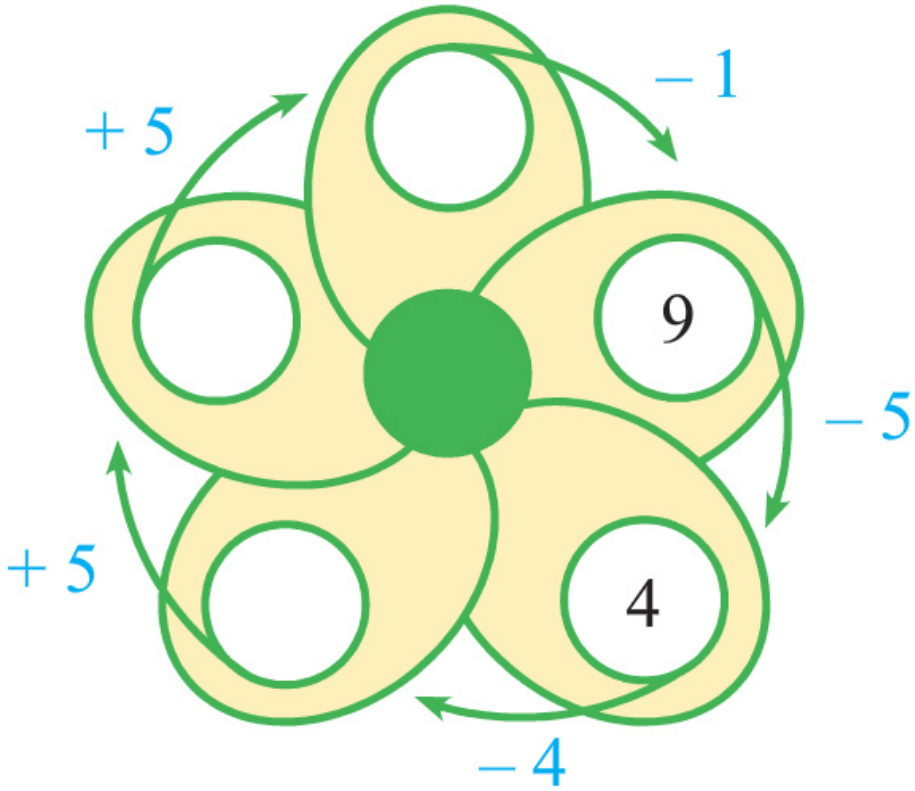